I am getting better at measuring and recording weight

Which of the two objects is heaviest or lightest?

Objects	Prediction	Results
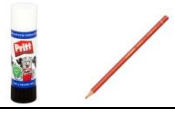		
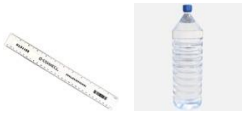		
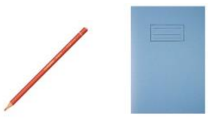		
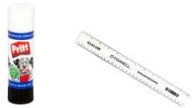		

Which object was the heaviest?

_____

Which object was the lightest?

_____

Can you think of or find two objects that are equal in weight?

_____